Name : ……..……

Form : ……..……

PROGRAM PENINGKATAN PRESTASI AKADEMIK SPM 2011

ADDITIONAL MATHEMATICS
Kertas 1
Ogos 2011
2 jam **Dua jam**

JANGAN BUKA KERTAS SOALAN INI SEHINGGA DIBERITAHU

1. *Tulis nama dan tingkatan anda pada ruangan yang disediakan.*
2. *Kertas soalan ini adalah dalam dwibahasa.*
3. *Soalan dalam bahasa Inggeris mendahului soalan yang sepadan dalam bahasa Melayu.*
4. *Calon dibenarkan menjawab keseluruhan atau sebahagian soalan sama ada dalam bahasa Inggeris atau bahasa Melayu.*
5. *Calon dikehendaki membaca maklumat di halaman belakang kertas soalan ini.*

Untuk Kegunaan Pemeriksa		
Soalan	Markah Penuh	Markah Diperolehi
1	2	
2	3	
3	4	
4	3	
5	3	
6	3	
7	3	
8	3	
9	2	
10	3	
11	3	
12	3	
13	3	
14	4	
15	2	
16	3	
17	4	
18	4	
19	3	
20	4	
21	4	
22	3	
23	3	
24	4	
25	4	
TOTAL	**80**	

Kertas soalan ini mengandungi 20 halaman bercetak

For examiner's use only

Answer **all** questions.
Jawab ***semua*** *soalan.*

1

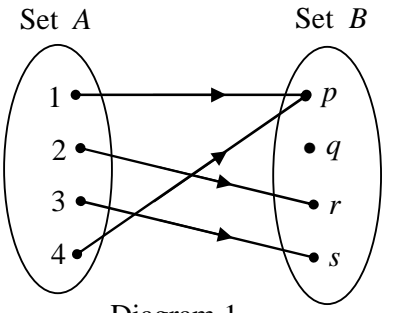

Diagram 1

Diagram 1 shows the relation between set *A* and set *B*.
Rajah 1 *menunjukkan hubungan antara set A dan set B.*

Rajah 1

(*a*) Plot the relation in the graph form,
Plotkan hubungan itu dalam bentuk graf,

(*b*) State the type of the relation .
Nyatakan jenis hubungan itu .

[2 *marks*]
[2 *markah*]

Answer/*Jawapan*:

(*a*)

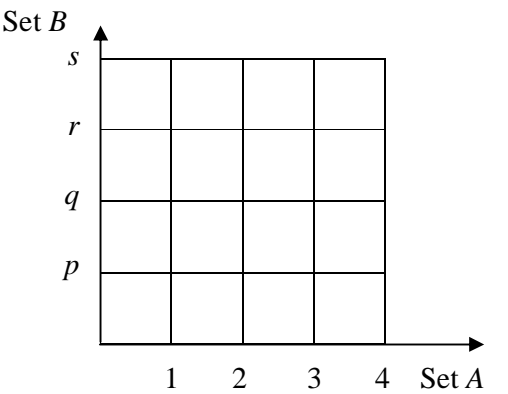

(*b*)

1

2

For examiner's use only

2 Given the function $h:x \to |3x-5|$.
Diberi fungsi $h:x \to |3x-5|$.

Find
Cari

(*a*) the image of -2,
imej bagi -2,

(*b*) the values of x such that $h(x)=4$.
nilai-nilai x dengan keadaan $h(x)=4$.

[3 *marks*]
[3 *markah*]

Answer/*Jawapan*:
(*a*)

(*b*)

2

3

3 Given the function $h(x)=2+3x$ and $k(x)=px-15$, find
Diberi fungsi $h(x)=2+3x$ *dan* $k(x)=px-15$, *cari*

(*a*) $h^{-1}(7)$,

(*b*) the value of p such that $kh(4)=13$.
nilai bagi p *dengan keadaan* $kh(4)=13$.

[4 *marks*]
[4 *markah*]

Answer/*Jawapan*:
(*a*)

(*b*)

3

4

For examiner's use only

4

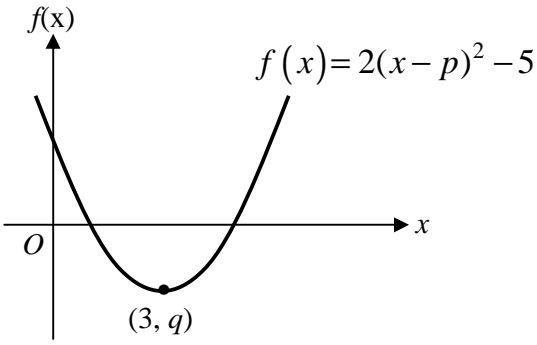

Diagram 4

Diagram 4 shows the graph of the function $f(x) = 2(x-p)^2 - 5$.

Rajah 4 *menunjukkan graf bagi fungsi* $f(x) = 2(x-p)^2 - 5$.

Rajah 4

The curve has the minimum point $(3, q)$.
Lengkung tersebut mempunyai titik minimum $(3, q)$.

State
Nyatakan

(*a*) the value of p,
nilai bagi p,

(*b*) the value of q,
nilai bagi q,

(*c*) the equation of the axis of symmetry.
persamaan bagi paksi simetri.

[3 *marks*]
[3 *markah*]

Answer/*Jawapan*:
(*a*)

(*b*)

(*c*)

4

3

For examiner's use only

5 Given that α and β are the roots of the quadratic equation $2x^2+5x+k=0$, where k is a constant.
Diberi α dan β adalah punca-punca bagi persamaan kuadratik $2x^2+5x+k=0$, dengan keadaan k ialah pemalar.

Find
Cari

(*a*) the value of $\alpha+\beta$,
nilai bagi $\alpha+\beta$,

(*b*) the value of k such that $\alpha\beta=3$.
nilai bagi k *dengan keadaan* $\alpha\beta=3$.

[3 *marks*]
[3 *markah*]

Answer/*Jawapan*:
(*a*)

(*b*)

5

3

6 Find the range of values of x for which $4x^2 \geq 3-4x$.

[3 *marks*]

Cari julat nilai-nilai x *bagi* $4x^2 \geq 3-4x$.

[3 *markah*]

Answer/*Jawapan*:

6

3

For examiner's use only

7 Solve the equation :
Selesaikan persamaan :

$$2^x = 5(2^{x+1}) - 144$$

[3 *marks*]
[3 *markah*]

Answer/*Jawapan*:

7

3

8 Solve the equation $\log_5 x = 1 + \log_5(x-4)$. [3 *marks*]

Selesaikan persamaan $\log_5 x = 1 + \log_5(x-4)$. [3 *markah*]

Answer/*Jawapan*:

8

3

For examiner's use only

9 The nth term of an arithmetic progression is given by $T_n = 11 - 3n$. Find the common difference of the progression.

Diberi sebutan ke-n bagi suatu janjang aritmetik ialah $T_n = 11 - 3n$. *Cari beza sepunya bagi janjang ini.*

[2 *marks*]
[2 *markah*]

Answer/*Jawapan*:

9

2

---

10 Given that 12, 6, 3, ... is a geometric progression, find the sum of the first 7 terms after the 3rd term of the progression.

Diberi 12, 6, 3, ... *ialah suatu janjang geometri*, *cari hasil tambah* 7 *sebutan pertama selepas sebutan ke*-3.

[3 *marks*]
[3 *markah*]

Answer/*Jawapan*:

10

3

For examiner's use only

11 Given $0\cdot471 + 0\cdot000471 + 0\cdot000000471 + ... = \frac{p}{333}$. Find the value of p.

Diberi $0\cdot471 + 0\cdot000471 + 0\cdot000000471 + ... = \frac{p}{333}$. *Cari nilai bagi* p.

[3 *marks*]
[3 *markah*]

Answer/*Jawapan*:

11 3

12

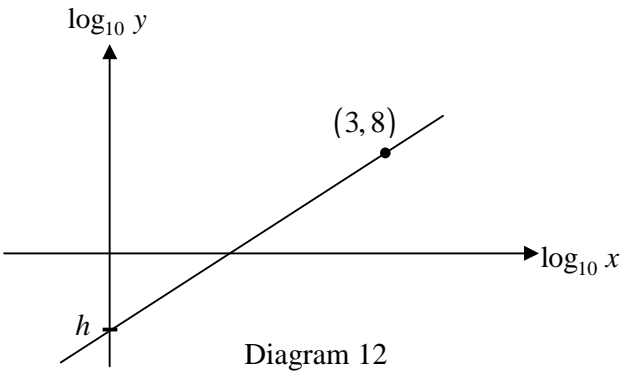

Diagram 12

Diagram 12 shows the straight line graph obtained by plotting $\log_{10} y$ against $\log_{10} x$.
Rajah 12 *menunjukkan graf garis lurus yang diperoleh dengan memplot* $\log_{10} y$ *melawan* $\log_{10} x$.

Rajah 12

The variables x and y are related by the equation $y = \frac{x^k}{10}$ where k is a constant. Find the value of h and of k.

Pembolehubah x dan y dihubungkan oleh persamaan $y = \frac{x^k}{10}$, *dengan keadaan k ialah pemalar. Cari nilai h dan nilai k.*

[3 *marks*]
[3 *markah*]

Answer/*Jawapan*:

12 3

For examiner's use only

13 Find the equation of a straight line that passes through the point $(5, 3)$ and perpendicular to the straight line $2y - 4x = 7$.

Cari suatu persamaan garis lurus yang melalui titik $(5, 3)$ *dan berserenjang dengan garis lurus* $2y - 4x = 7$.

[3 *marks*]
[3 *markah*]

Answer/*Jawapan*:

13

3

14 Given points $A(k, 3k)$, $B(-2, 1)$ and $C(3, 2)$. Find the values of k if the area of the triangle ABC is $10 \cdot 5$ unit².

Diberi titik $A(k, 3k)$, $B(-2, 1)$ *dan* $C(3, 2)$. *Cari nilai-nilai bagi* k *jika luas segi tiga ABC ialah* $10 \cdot 5$ unit².

[4 *marks*]
[4 *markah*]

Answer/*Jawapan*:

14

4

For examiner's use only

15

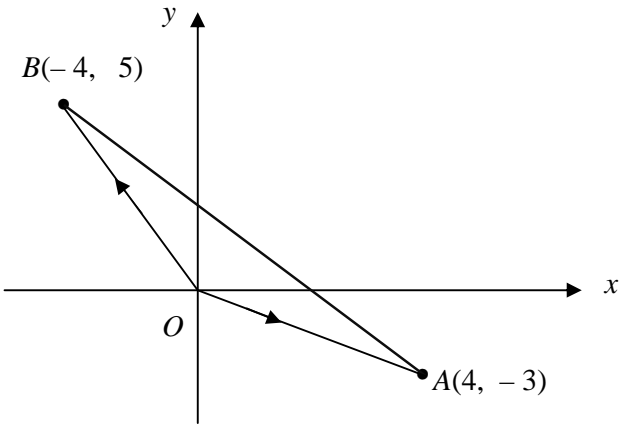

Diagram 15

Diagram 15 shows two vectors, $\overrightarrow{OA}$ and $\overrightarrow{OB}$.

Rajah 15 *menunjukkan dua vektor,* $\overrightarrow{OA}$ *dan* $\overrightarrow{OB}$.

Rajah 15

Express $\overrightarrow{BA}$ in the form $x\underline{i} + y\underline{j}$.
Ungkapkan $\overrightarrow{BA}$ *dalam bentuk* $x\underline{i} + y\underline{j}$.

[2 *marks*]
[2 *markah*]

Answer/*Jawapan*:

15

2

For examiner's use only

16

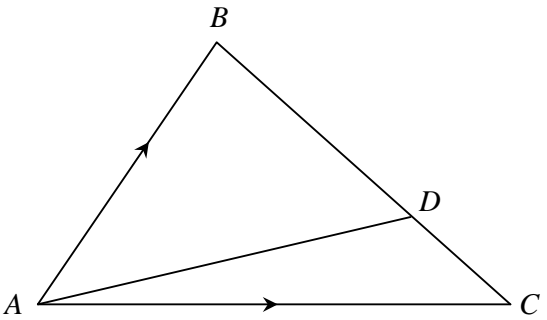

Diagram 16
Rajah 16

Diagram 16 shows a triangle *ABC* and D is a point on *BC*. Given $\overrightarrow{AB} = 3\underset{\sim}{i} + 7\underset{\sim}{j}$, $\overrightarrow{AC} = 11\underset{\sim}{i} + 3\underset{\sim}{j}$ and $BD = 3DC$, find $\overrightarrow{AD}$.

Rajah 16 *menunjukkan segi tiga* ABC *dan* D *ialah satu titik pada* BC. *Diberi* $\overrightarrow{AB} = 3\underset{\sim}{i} + 7\underset{\sim}{j}$, $\overrightarrow{AC} = 11\underset{\sim}{i} + 3\underset{\sim}{j}$ *dan* $BD = 3DC$, *cari* $\overrightarrow{AD}$.

[3 *marks*]
[3 *markah*]

Answer/*Jawapan*:

16

3

For examiner's use only

17

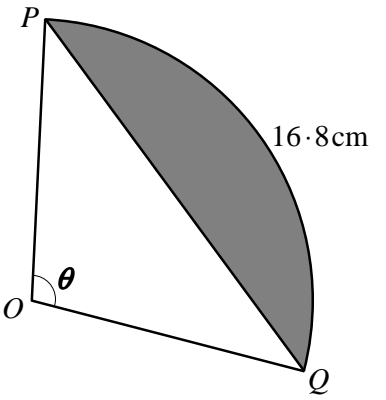

Diagram 17
Rajah 17

Diagram 17 shows a sector *OPQ* of a circle with centre *O* and radius of 7 cm. Given the length of the arc *PQ* is $16 \cdot 8$ cm.
Rajah 17 *menunjukkan sektor OPQ bagi sebuah bulatan berpusat O dan jejari* 7 cm. *Diberi panjang lengkok PQ ialah* $16 \cdot 8$ cm.

Find
Cari

(*a*) the value of θ in radians,
nilai bagi θ *dalam radian*,

(*b*) the area, in cm^2, of the shaded region.
luas, dalam cm^2, *kawasan berlorek*.

[4 *marks*]
[4 *markah*]

Answer/*Jawapan*:
(*a*)

(*b*)

17

4

---

18 Solve the equation $3\sin 2x = 2\cos x$ for $0^\circ \le x \le 360^\circ$.
Selesaikan persamaan $3\sin 2x = 2\cos x$ *bagi* $0^\circ \le x \le 360^\circ$.

[4 *marks*]
[4 *markah*]

Answer/*Jawapan*:

18

4

For examiner's use only

19 Given $\int_1^3 f(x)\,dx = 5$ and $\int_3^1 g(x)\,dx = 2$. Find the value of $\int_1^3 \left[2f(x) - g(x)\right]dx$.

Diberi $\int_1^3 f(x)\,dx = 5$ *dan* $\int_3^1 g(x)\,dx = 2$. *Cari nilai* $\int_1^3 \left[2f(x) - g(x)\right]dx$.

[3 *marks*]
[3 *markah*]

Answer/*Jawapan*:

19

3

---

20 It is given that $y = \dfrac{2x+1}{x-3}$, $x \neq 3$.

Diberi bahawa $y = \dfrac{2x+1}{x-3}$, $x \neq 3$.

Find
Cari

(*a*) the value of $\dfrac{dy}{dx}$ when $x = 4$,

nilai bagi $\dfrac{dy}{dx}$ *apabila* $x = 4$,

(*b*) the approximate change in y when x increases from 4 to $4 \cdot 01$.
perubahan kecil bagi y *apabila* x *bertambah dari* 4 *kepada* $4 \cdot 01$.

[4 *marks*]
[4 *markah*]

Answer/*Jawapan*:
(*a*)

(*b*)

20

4

For examiner's use only

21 Point A lies on the curve $y = 2x^4 - x$, find the coordinates of point A where the gradient of the normal at point A is $-\frac{1}{7}$.

Titik A terletak pada lengkung $y = 2x^4 - x$, cari koordinat bagi titik A dengan keadaan kecerunan normal pada titik A ialah $-\frac{1}{7}$.

[4 *marks*]
[4 *markah*]

Answer/*Jawapan*:

21

4

22 The standard deviation of a set of six numbers is $\sqrt{15}$. Given that the sum of square for the set of numbers is 144. Find the new mean when a number 10 is added to this set.

Sisihan piawai bagi satu set yang terdiri daripada enam nombor ialah $\sqrt{15}$. Diberi bahawa hasil tambah kuasa dua bagi nombor-nombor tersebut ialah 144. *Cari min baru apabila satu nombor* 10 *ditambah kepada set ini.*

[3 *marks*]
[3 *markah*]

Answer/*Jawapan*:

22

3

For examiner's use only

23 Diagram 23 shows 3 letters and 4 digits.
Rajah 23 *menunjukkan* 3 *huruf dan* 4 *angka.*

A B C 1 2 3 4

Diagram 23
Rajah 23

A code is to be formed using those letters and digits. The code must consist of 2 letters followed by 3 digits. How many codes can be formed if no letter or digit is repeated in each code?

Satu kod dibentuk menggunakan huruf-huruf dan angka-angka berkenaan. Kod ini mesti menggunakan 2 *huruf dan diikuti dengan* 3 *angka. Berapa kod yang boleh dibentuk dengan tiada huruf dan angka yang berulang?*

[3 *marks*]
[3 *markah*]

Answer/*Jawapan*:

23

3

---

24 In an athletic championship, the probability that an athlete is being chosen to take part in the 100 m event is $\frac{3}{7}$ and in the 800 m event is $\frac{2}{5}$.
Dalam satu kejohanan olahraga, kebarangkalian bahawa seorang peserta dipilih untuk mengambil bahagian dalam acara 100 *m ialah* $\frac{3}{7}$ *dan acara* 800 *m ialah* $\frac{2}{5}$.

Find the probability that the athlete will be chosen to take part in
Cari kebarangkalian peserta itu dipilih untuk mengambil bahagian dalam

(*a*) both the events,
kedua-dua acara,

(*b*) at least one event.
sekurang-kurangnya satu acara.

[4 *marks*]
[4 *markah*]

Answer/*Jawapan*:
(*a*)

(*b*)

24

4

For examiner's use only

25 The random variable X is normally distributed with a mean of 62 and a standard deviation of 3.

Pembolehubah rawak X bertaburan normal dengan min 62 *dan sisihan piawai* 3.

Find the value of
Cari nilai bagi

(*a*) $P(X > 65)$,

(*b*) k if $P(X > k) = 0 \cdot 6915$.
k *jika* $P(X > k) = 0 \cdot 6915$.

[4 *marks*]
[4 *markah*]

Answer/*Jawapan*:
(*a*)

(*b*)

25

4

END OF QUESTION PAPER
KERTAS SOALAN TAMAT